2021 WORKSHEET 2

MATHEMATICS YEAR 8

Answer all the questions with necessary working in your Mathematics Activity book.

1. The **place value** of **7** in the number 6**7**8,354 is _____. **(1 mark)**

2.

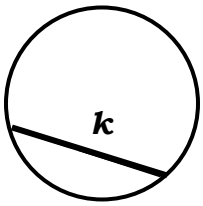

The line ***k*** in the circle below is called a _____. **(1 mark)**

3. What is the value of x when $8x + 4 = 28$? _____ **(2 marks)**

4.

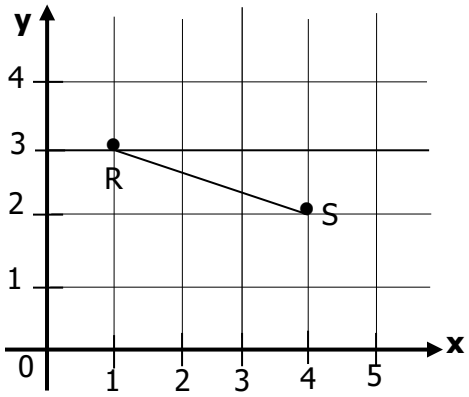

What are the coordinates of Point S? _____ **(1 mark)**

5.

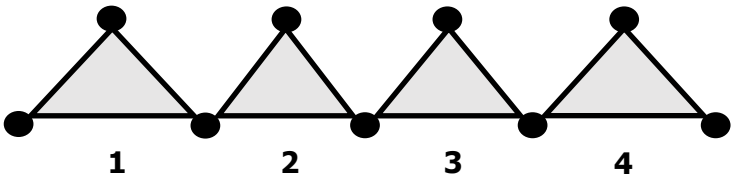

Using the pattern below, find out how many dots will make 9 triangles?

(1 mark)

6.

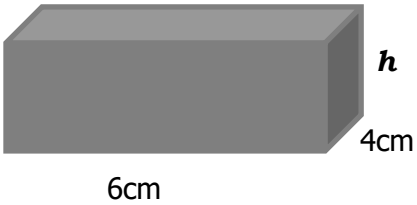

What would be the height ***(h)*** of this prism if the volume is 72cm³?

(2 marks)

8